Circular Motion Scenarios
The Curve

IB PHYSICS | CIRCULAR MOTION

IB Physics Data Booklet

Sub-topic 6.1 – Circular motion

$$v = \omega r$$

$$a = \frac{v^2}{r} = \frac{4\pi^2 r}{T^2}$$

$$F = \frac{mv^2}{r} = m\omega^2 r$$

v – linear velocity (m s^{-1})

ω – angular velocity (rad s^{-1})

r – radius (m)

T – period (s)

a – centripetal acceleration (m s^{-2})

F – centripetal force (N)

Skidding Around a Curve

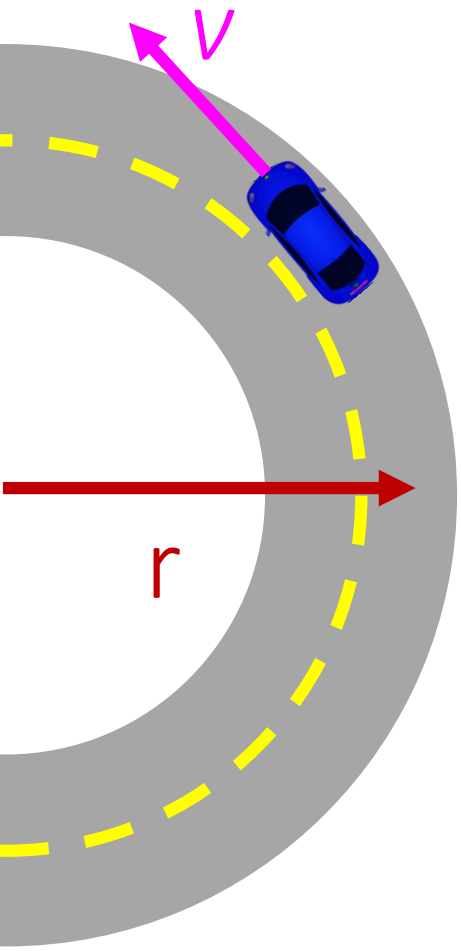

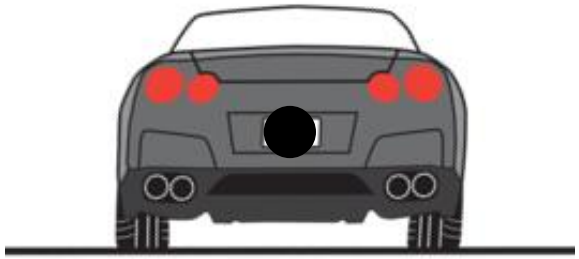

What is providing the centripetal force causing the car to move around the curve?

Skidding Around a Curve

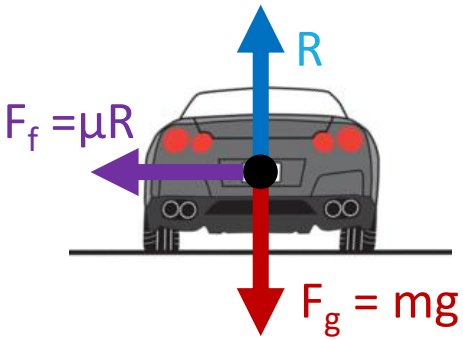

A car of mass 1240 kg moves around a bend of radius 63 m on a horizontal road at a speed of 18 m s^{-1}. If the car was to be driven any faster there would not be enough friction and it would begin to skid.

What is the coefficient of friction between the road and the tires?

Banked Curve

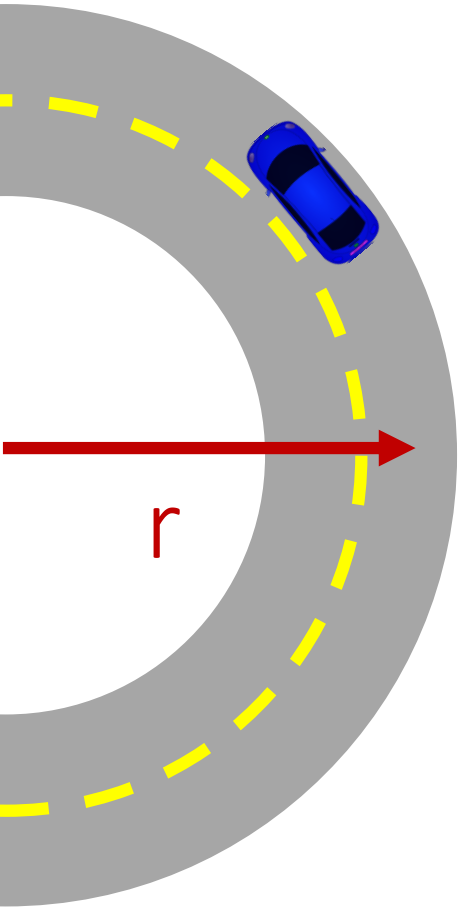

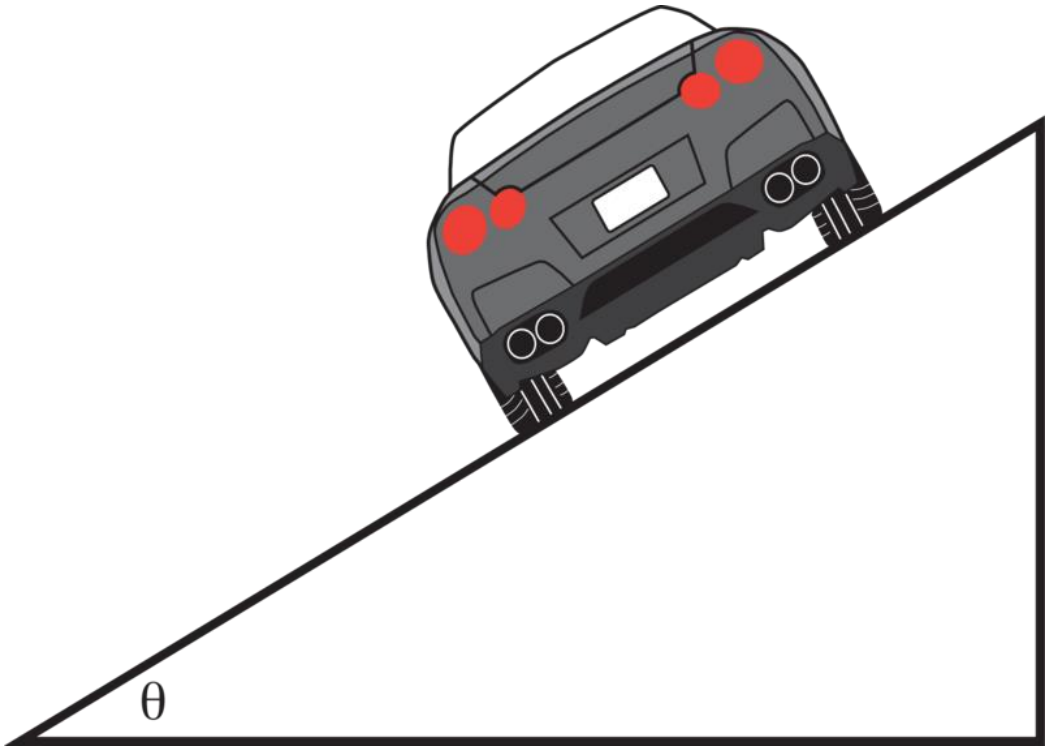

All Together Now!

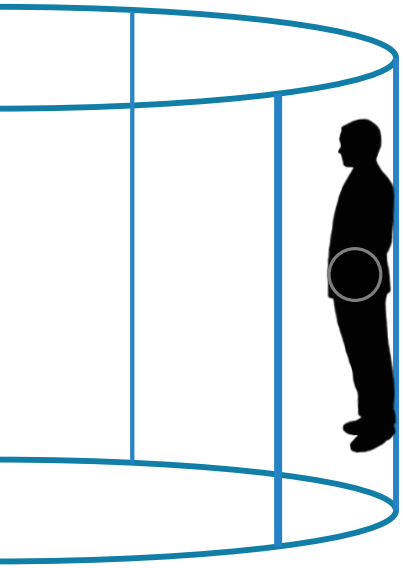

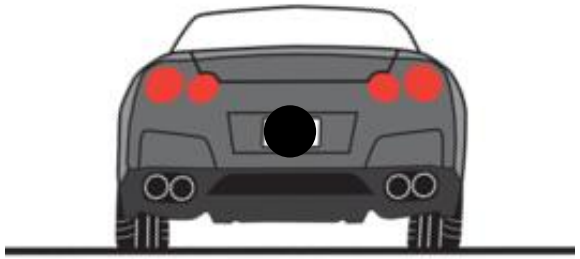

Lesson Takeaways

- ❑ I can draw a free body diagram and solve a problem when circular motion is produced by a **friction force**