Graphing Calculations

IB PHYSICS | SCIENCE SKILLS

Using a Mathematical Model | 1

Data Table

x data	y data
Diameter (cm)	**# of pennies**
6	7
8	12
10	20
12	30
14	42

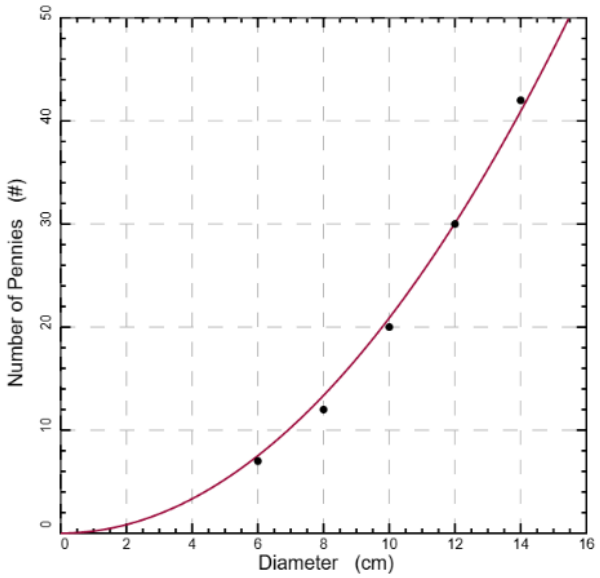

Graph with Line of Fit

Roughly how many pennies would fit in a 50-cm diameter circle?

Select a model

- ☐ Proportional ($y = Ax$)
- ☐ Linear ($y = Ax + B$)
- ☐ **Square Law ($y = Ax^2$)**
- ☐ Inverse ($y = A/x$)
- ☐ Inverse Square ($y = A/x^2$)

A = **0.209**

y → p (pennies)

x → D (diameter)

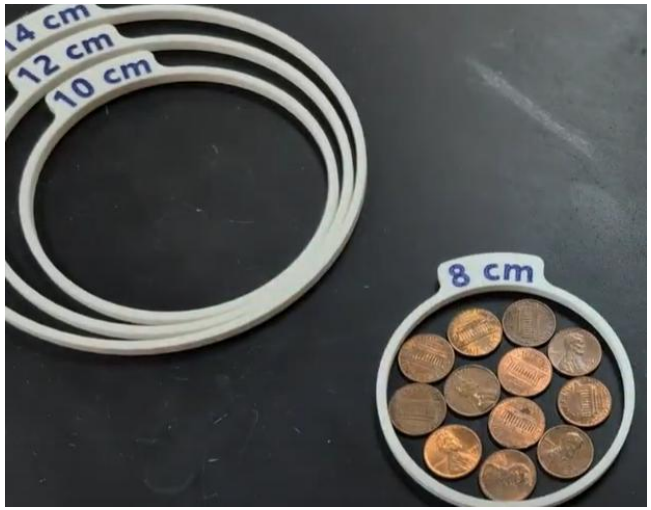

Best fit equation with substitutions

$y = Ax^2$

$p = 0.209D^2$

Using a Mathematical Model | 2

Data Table

x data	y data
Time (s)	**Distance (m)**
0	**0**
1.28	**0.5**
2.46	**1.0**
4.19	**1.5**
4.91	**2.0**

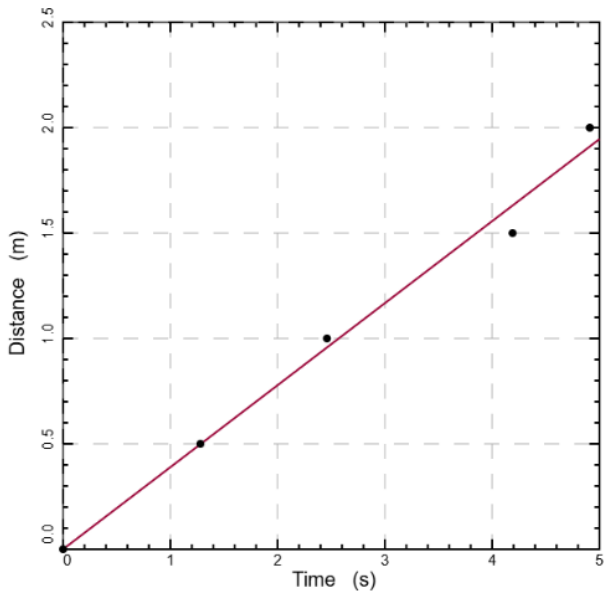

Graph with Line of Fit

Select a model

- ☐ **Proportional (y = Ax)**
- ☐ Linear (y = Ax + B)
- ☐ Square Law ($y = Ax^2$)
- ☐ Inverse (y = A/x)
- ☐ Inverse Square ($y = A/x^2$)

A = **0.389**

y → d (distance)

x → t (time)

Best fit equation with substitutions

y = Ax

d = 0.389t

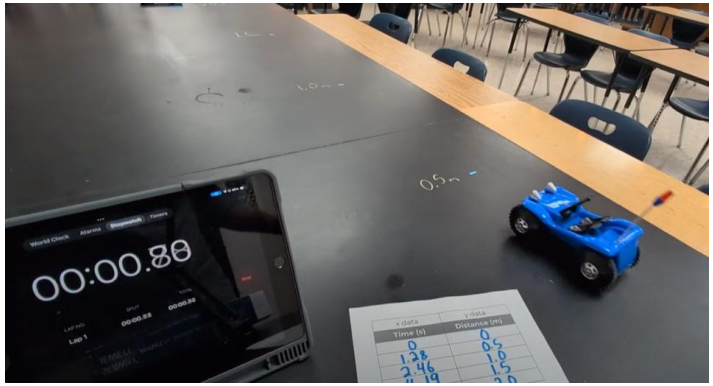

How long would it take this toy car to travel 400 m?

Slope

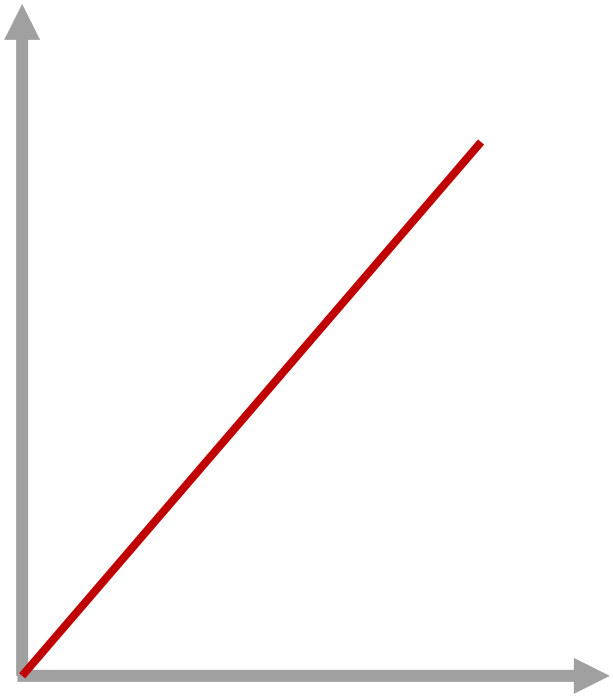

Equation
Value
Units

Slope as Velocity

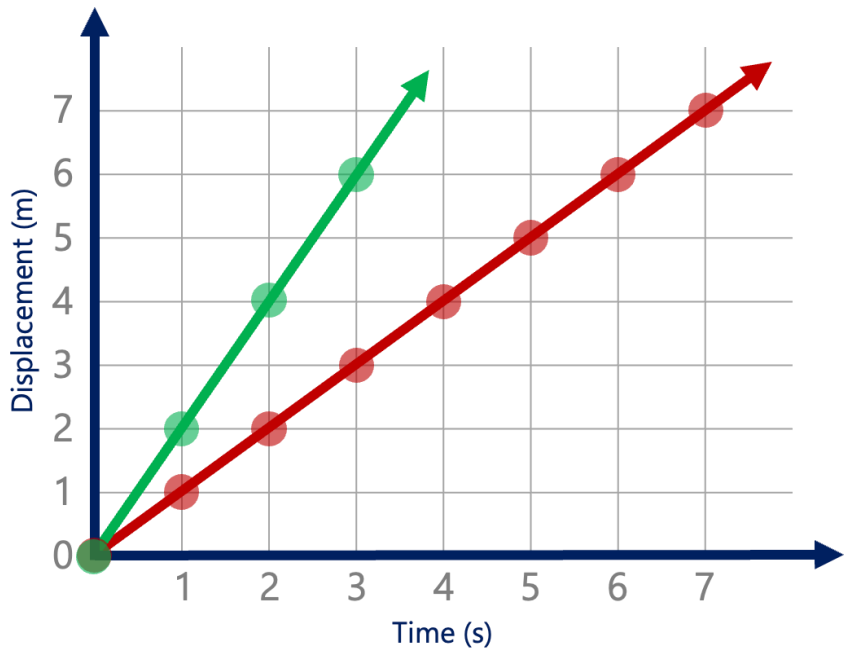

Equation
Value
Value
Units

Slope as Acceleration

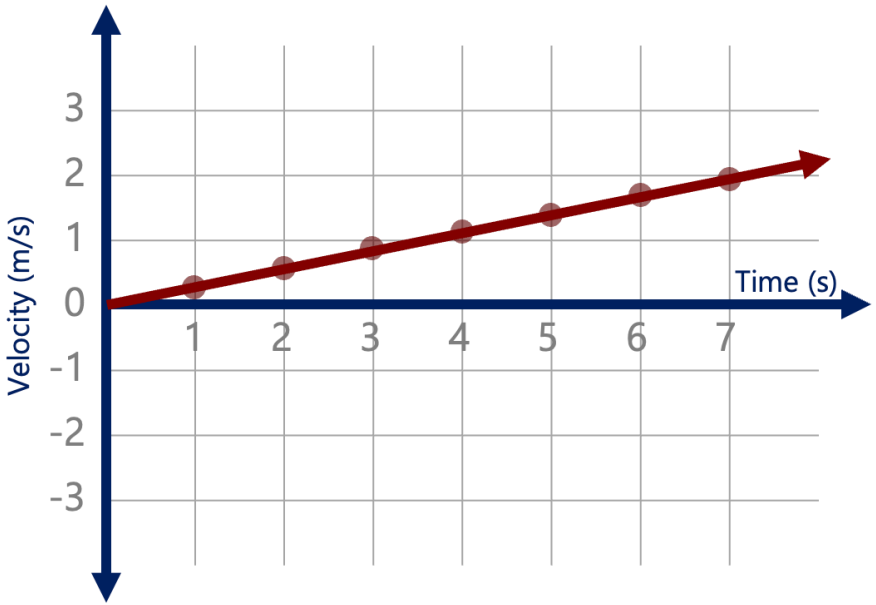

Equation
Value
Units

Y-Intercept has Meaning Too!

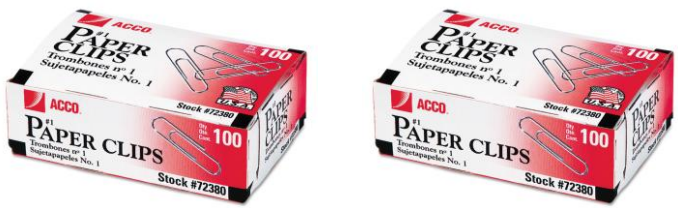

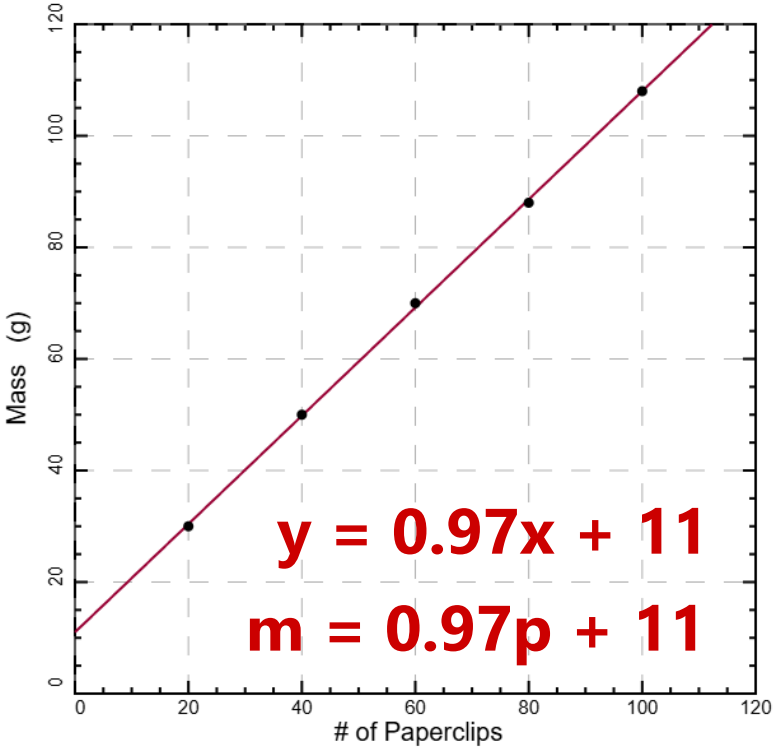

Graph of paperclip boxes with different numbers of paperclips

Slope	**Value** (with units)	
	Meaning	
Y-Intercept	**Value** (with units)	
	Meaning	

Area

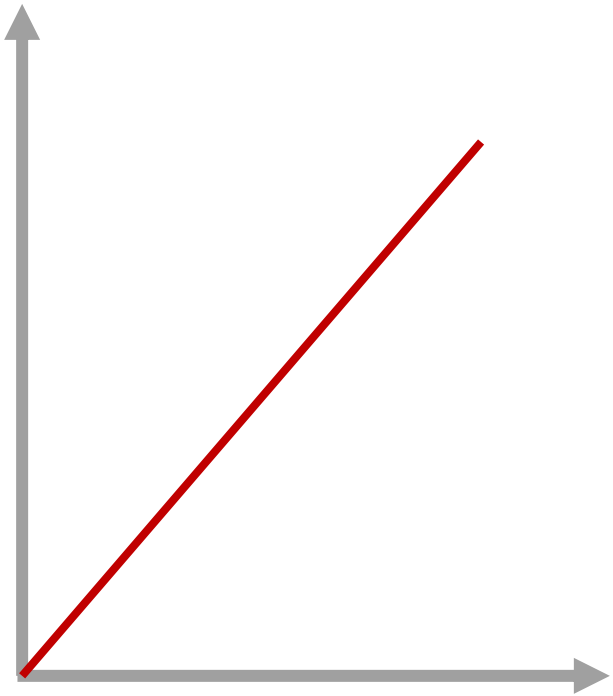

Equation
Value
Units

Area as Displacement

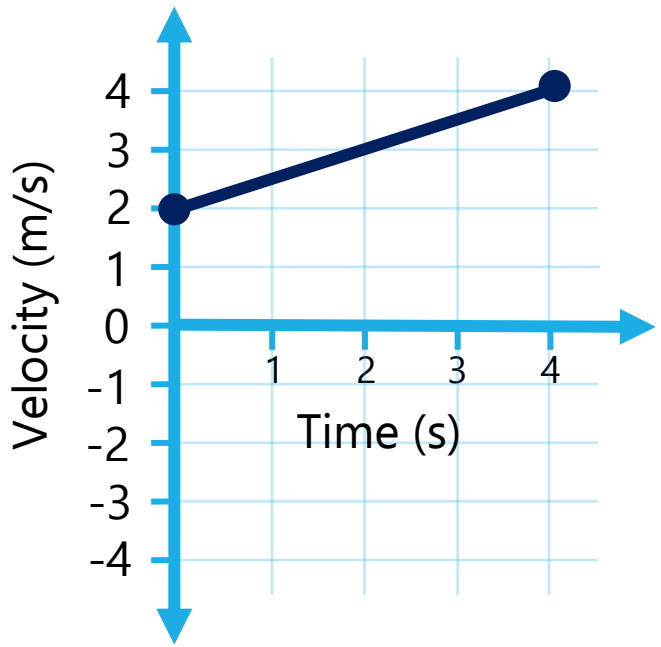

Equation
Value
Units

Try it…

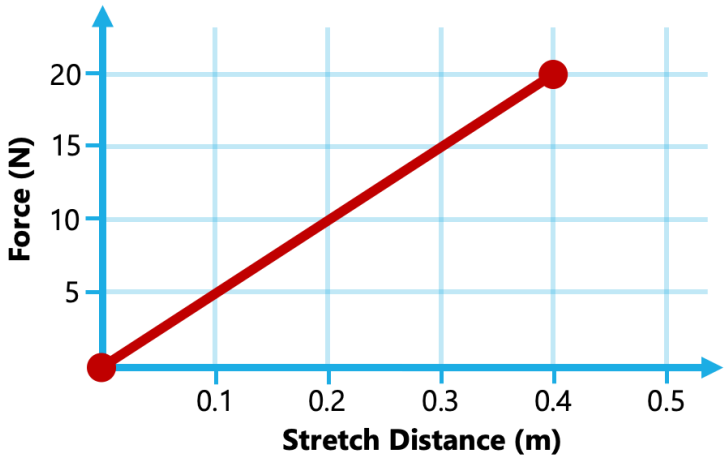

Slope

Equation
Value
Units

Area

Equation
Value
Units

Try it…

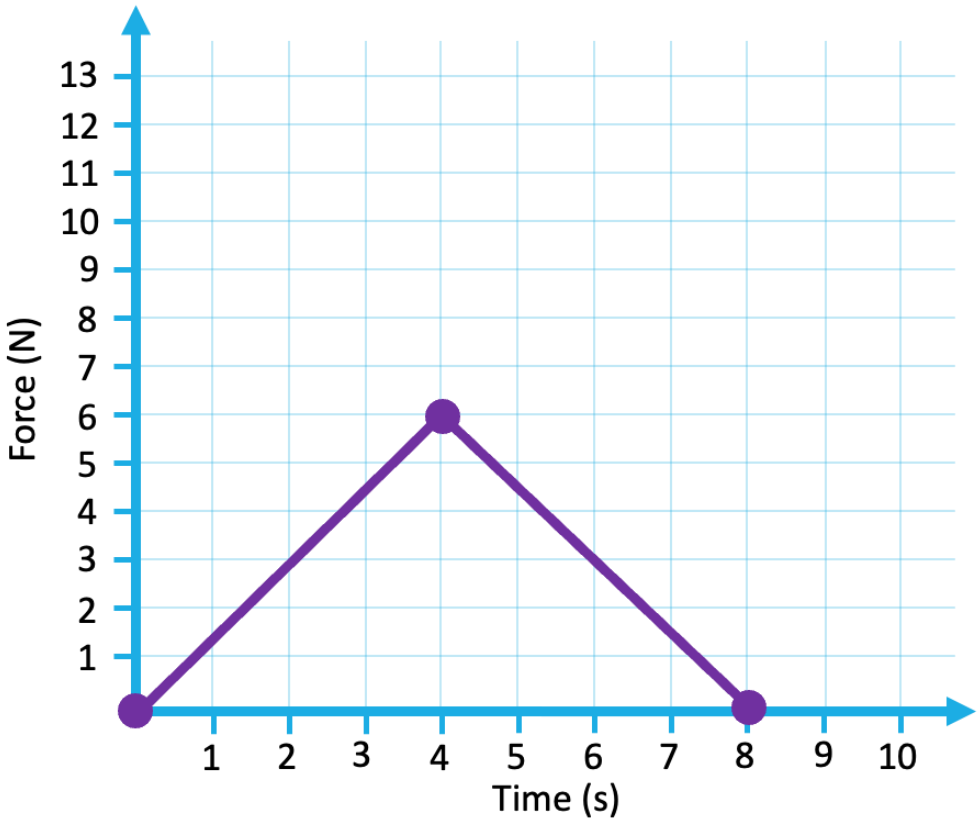

You have been asked to calculate something called **impulse** with units of "N x s". What is this value?

Lesson Takeaways

A.1

- ❑ I can use a mathematical model to make a prediction
- ❑ I can determine the equation, values, and units for the slope of a graph
- ❑ I can determine the equation, values, and units for the area of a graph
- ❑ I can identify strategies to calculate displacement, velocity, and acceleration from a graph